LANTERNS

©2020 Khadijah and Cat
©2020 S2SPROUT

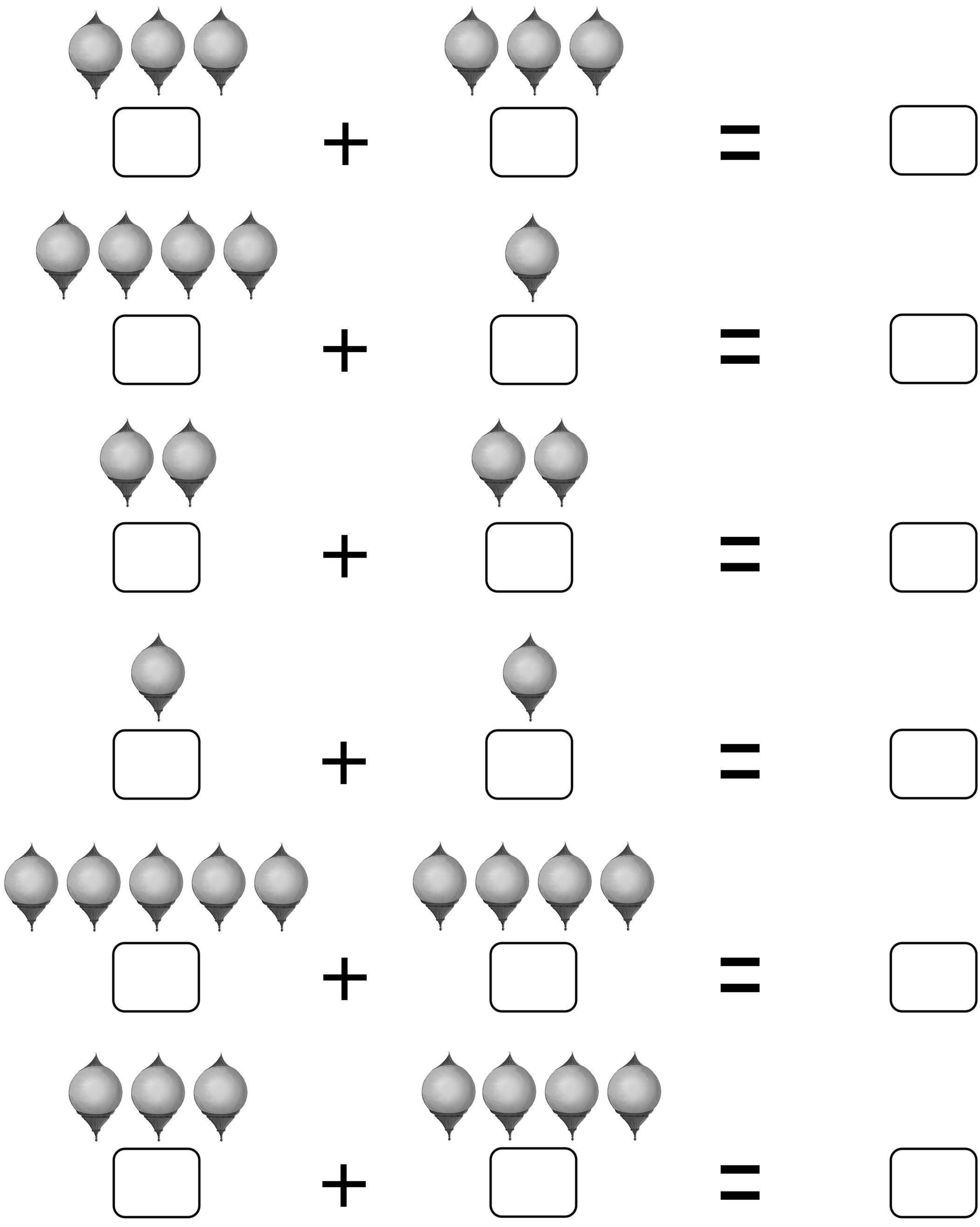

Count the lanterns in each group. Write the number in each box. Write the sum in the last box.